İLKOKUL DOKÜMANLARI
DÜŞÜNDÜREN ETKİNLİKLER
UZUNLUKLARI ÖLÇME

Adı Soyadı : _____

1. Aşağıdaki varlıklardan **daha uzun** olanları işaretleyelim.

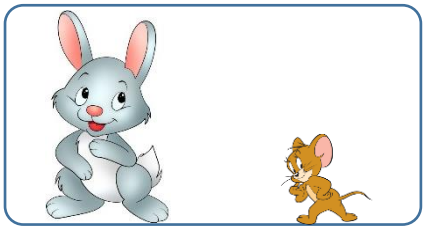

☐ ☐

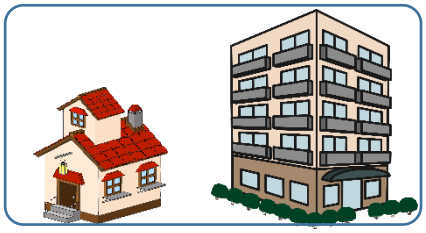

☐ ☐

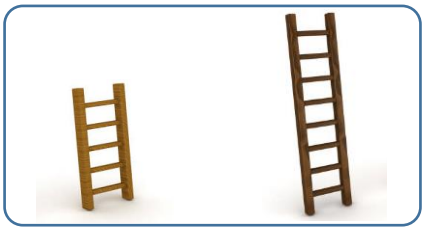

☐ ☐

2. Aşağıdaki varlıklardan **daha kısa** olanları işaretleyelim.

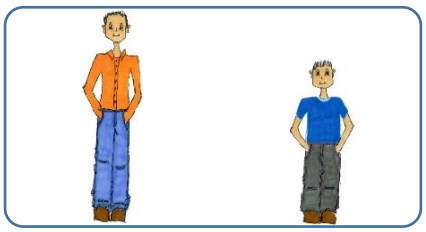

☐ ☐

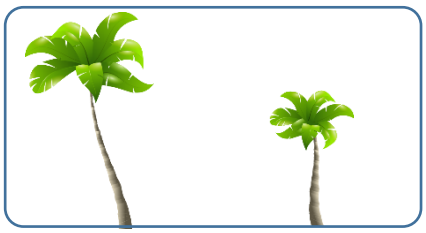

☐ ☐

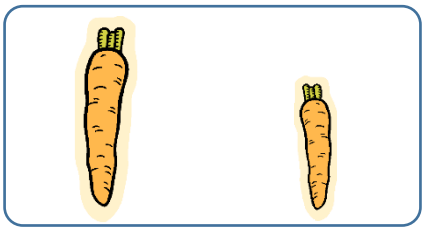

☐ ☐

3. Aşağıdaki varlıkları **uzundan kısaya** doğru numaralandırarak sıralayalım.

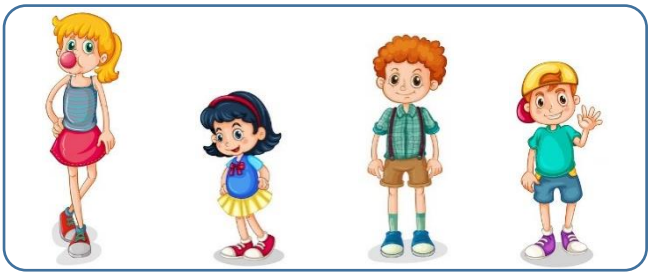

1 ☐ ☐ ☐

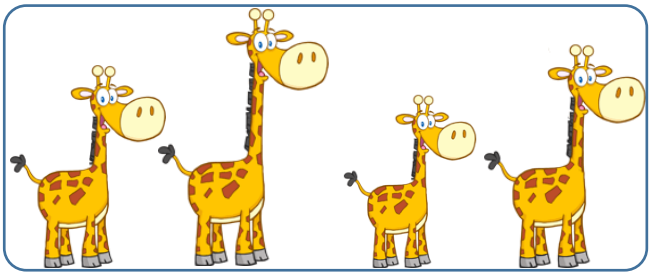

☐ ☐ ☐ 2

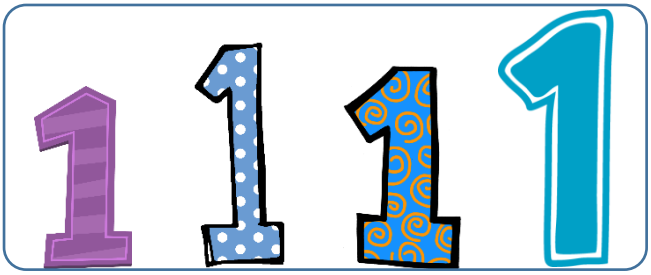

☐ ☐ ☐ ☐

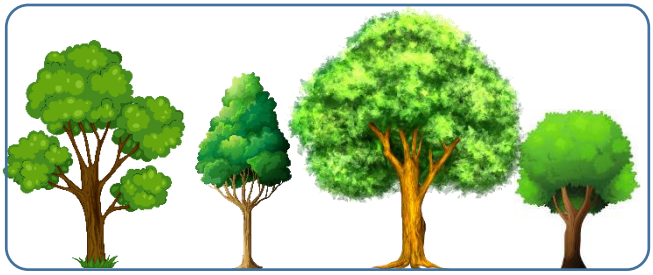

☐ ☐ ☐ ☐

4.

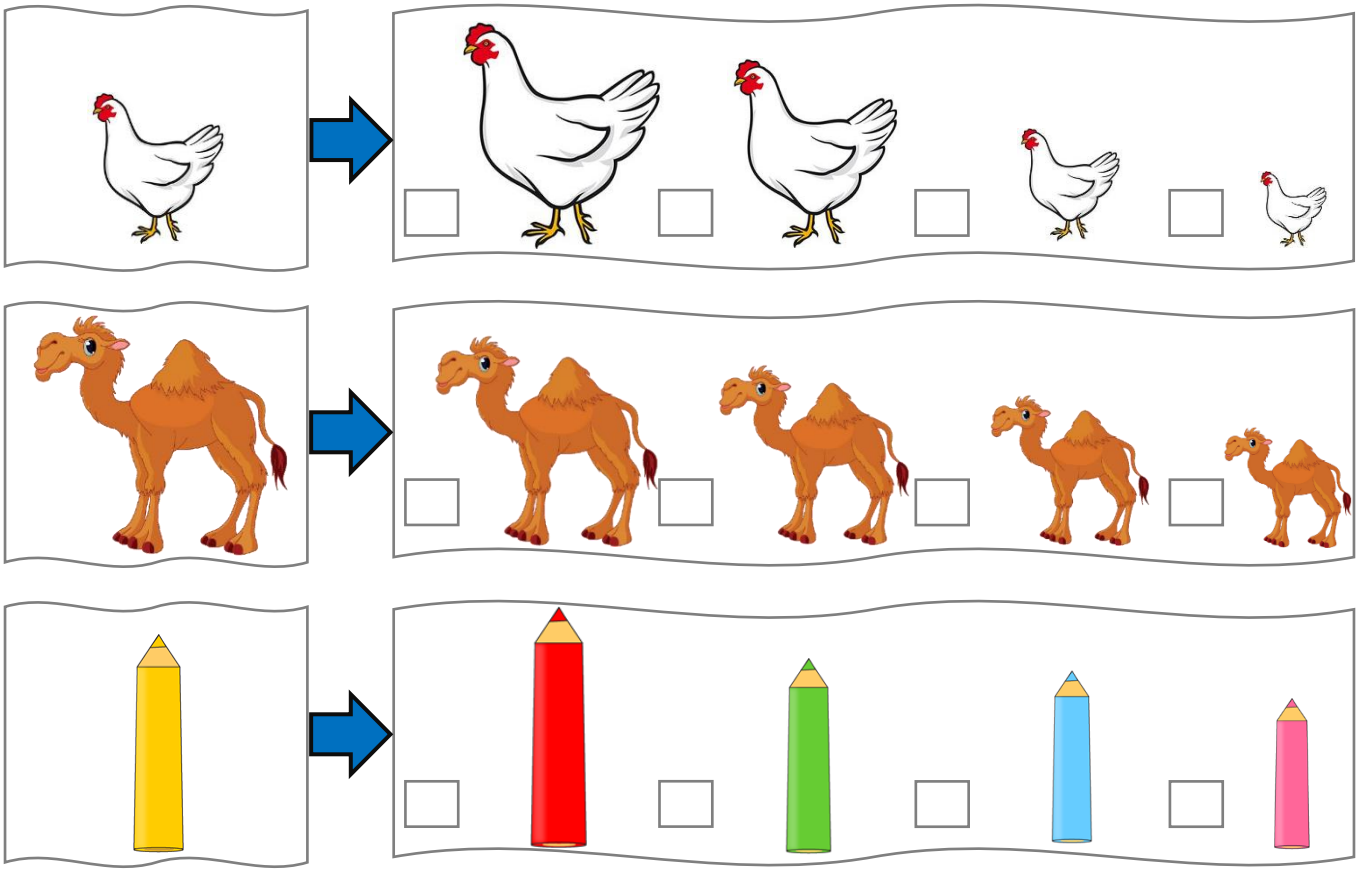

Başta verilen varlığın uzunluk sırasındaki yerini işaretleyelim.

5. Aşağıdaki varlıkların uzunluklarını tahmin edip yazalım.

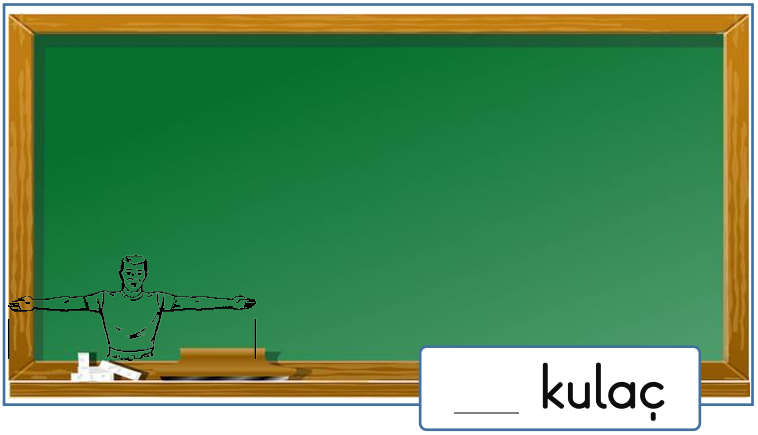

___ kulaç

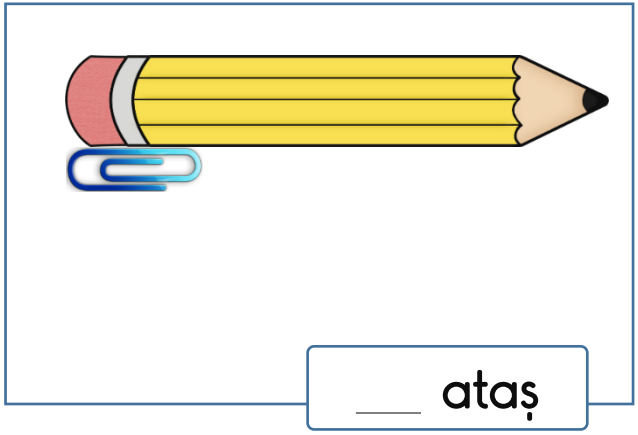

___ ataş

6.

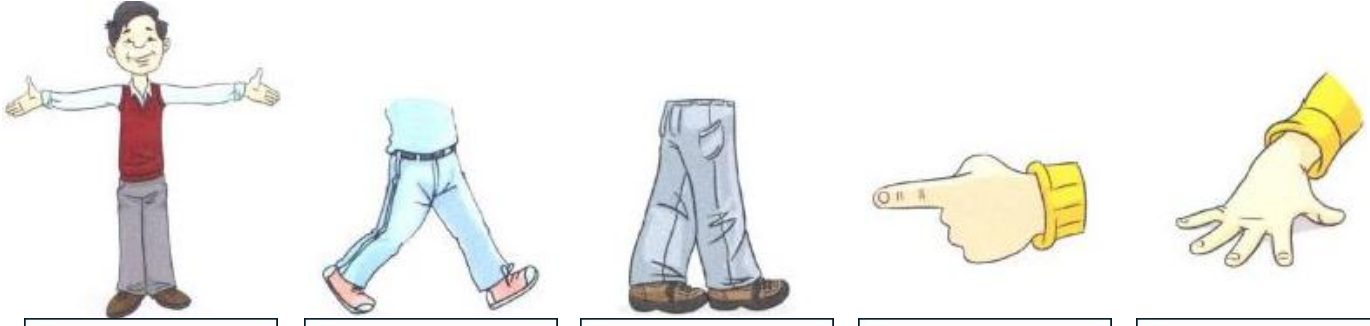

Aşağıdaki uzunluk ölçme birimlerinin adlarını yazalım.