Adı :..... **Soyadı :**..... **Sınıfı / No:**...../.....

Aşağıdaki besinlerden sıvı olanları işaretleyelim.

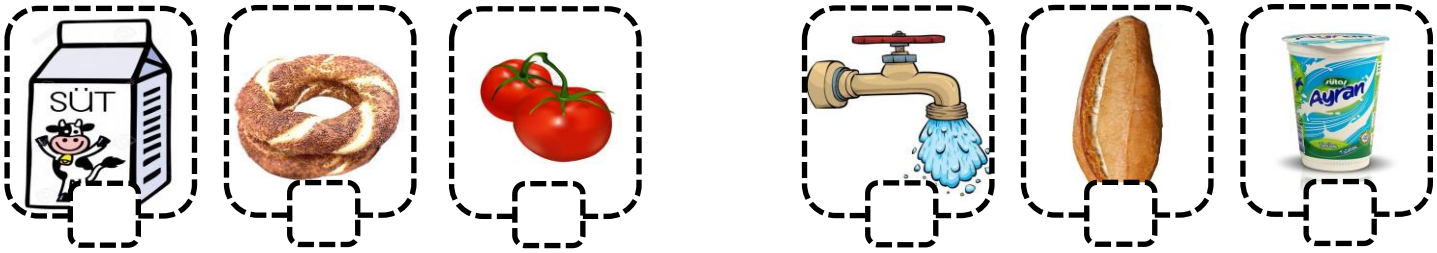

Yanda verilen kapları hangi kapla daha çabuk doldurabiliriz işaretleyelim.

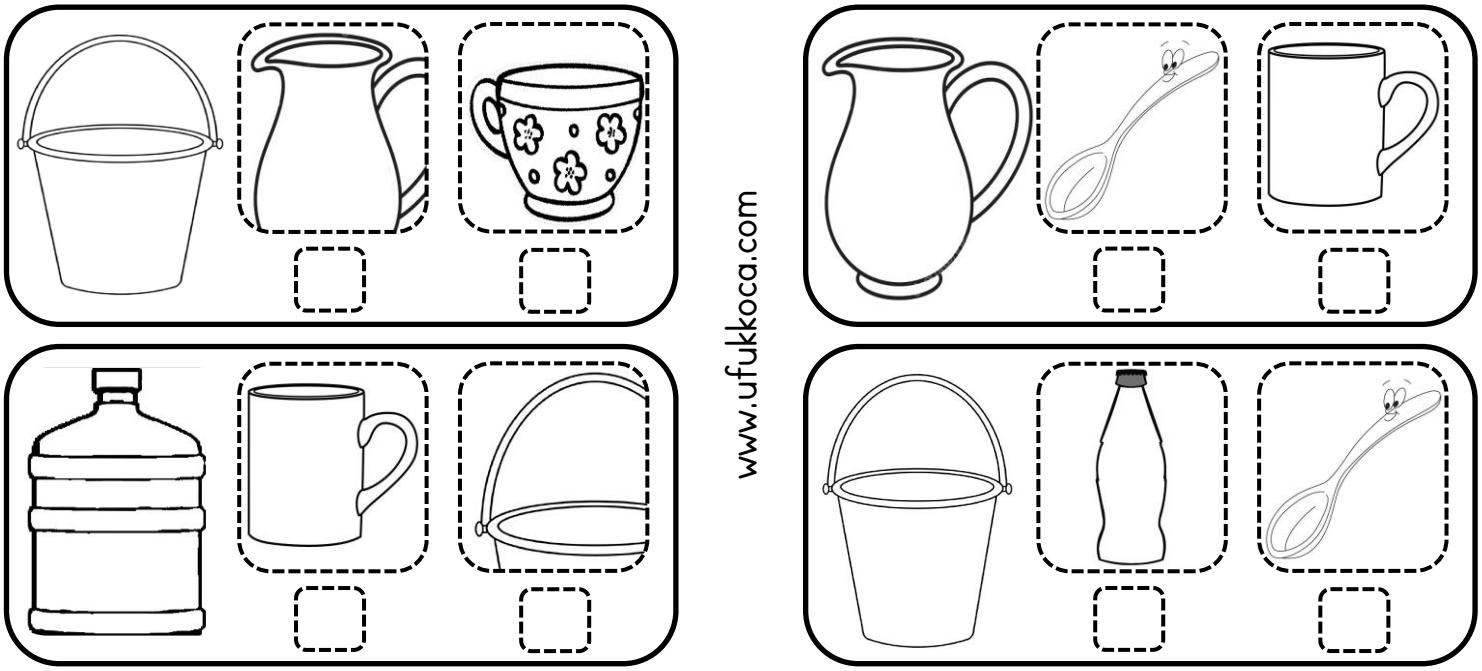

www.ufukkoca.com

Aşağıdaki kapları alabileceği sıvı miktarına göre büyükten küçüğe sıralayınız.

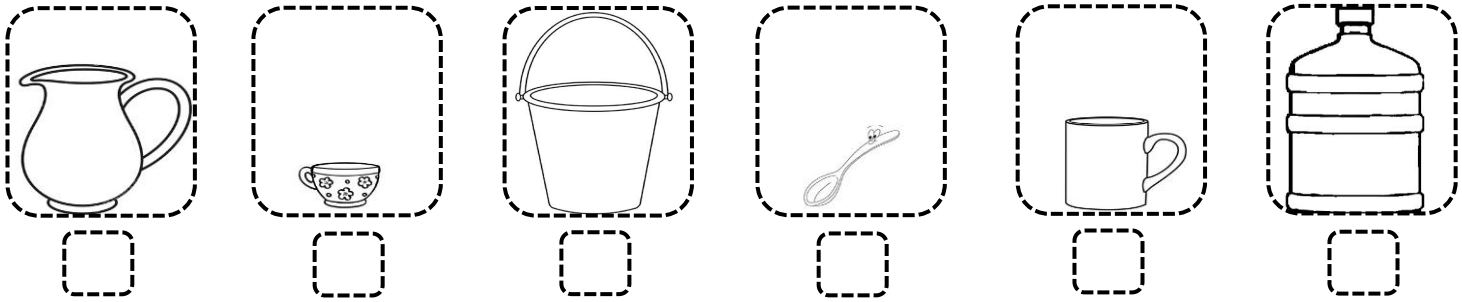

Aşağıdaki kaplardaki sıvı miktarlarını çoktan aza doğru sıralayalım.

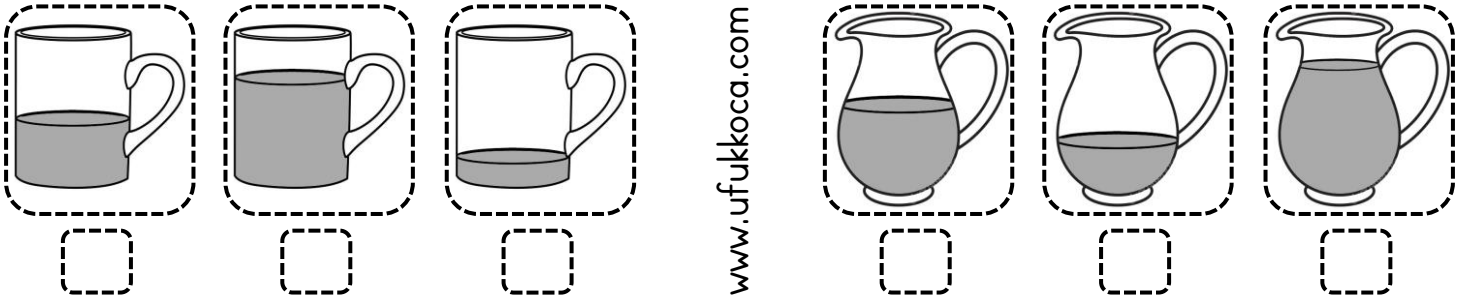

www.ufukkoca.com

Adı :..... **Soyadı :**..... **Sınıfı / No:**...../.....

Aşağıdaki kaplardaki sıvı miktarlarını çoktan aza doğru sıralayalım.

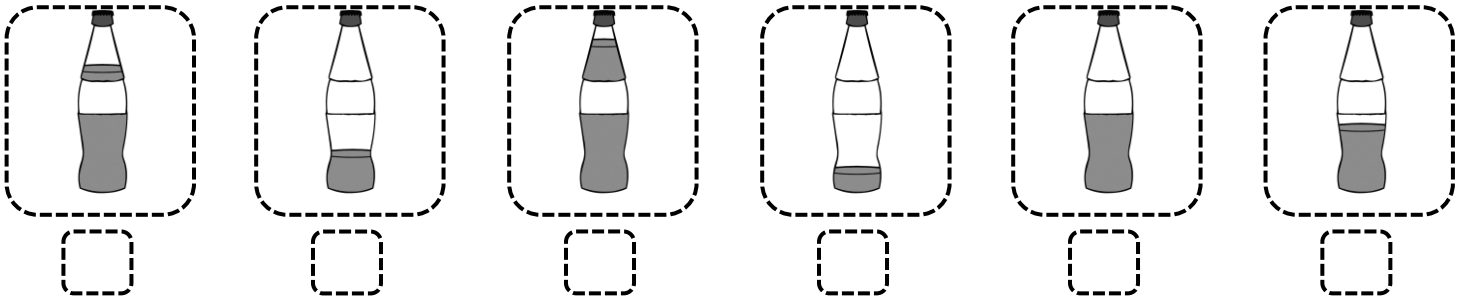

Aşağıdaki şişelere altında yazan miktar kadar sıvı dolduralım.

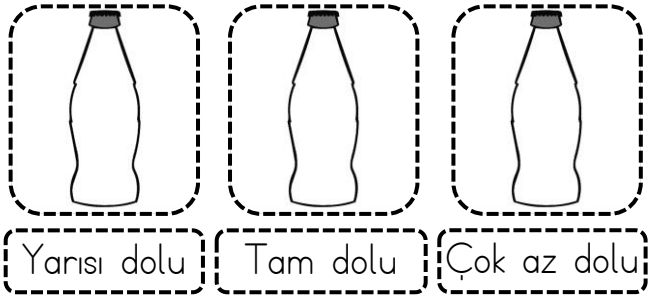

www.ufukkoca.com

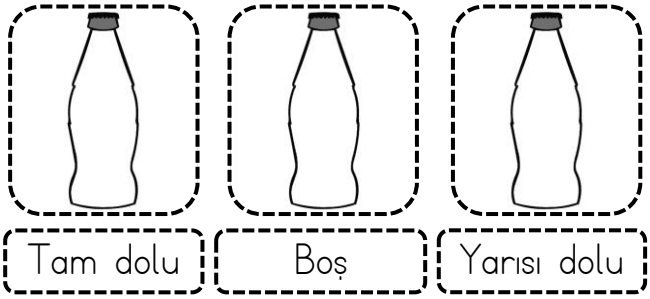

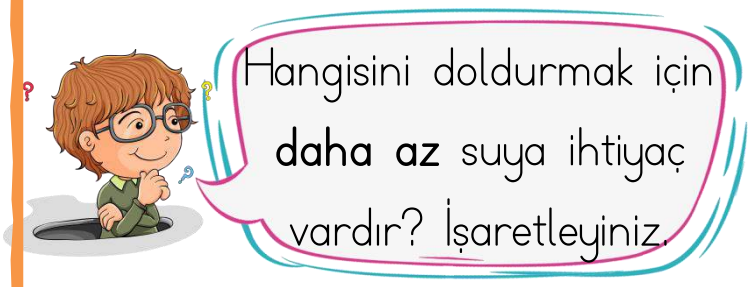

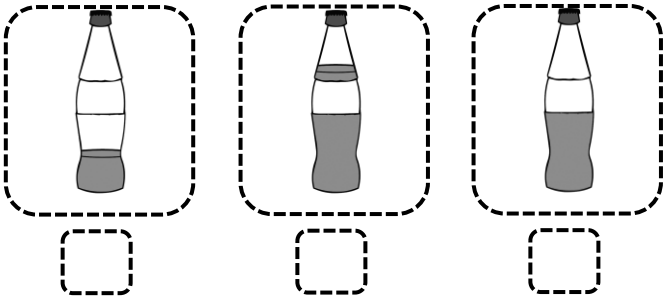

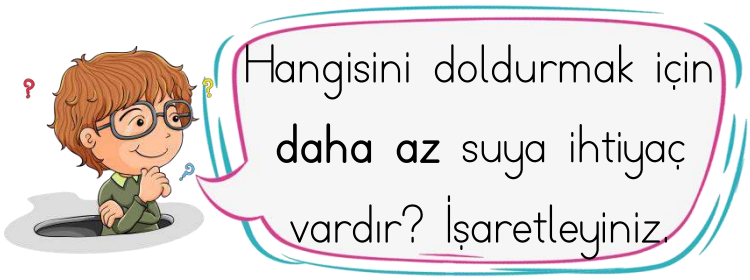

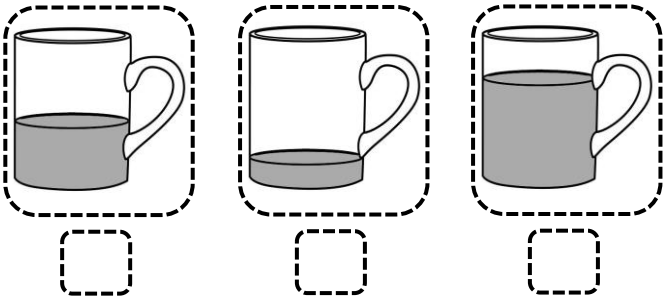

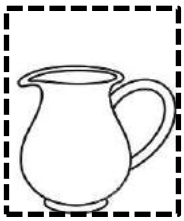

Sürahi su ile doludur. Hangi kaba boşaltırsak su taşar? Boyayınız.

www.ufukkoca.com

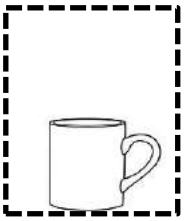

Bardak su ile doludur. Hangi kaba boşaltırsak su taşar? Boyayınız.

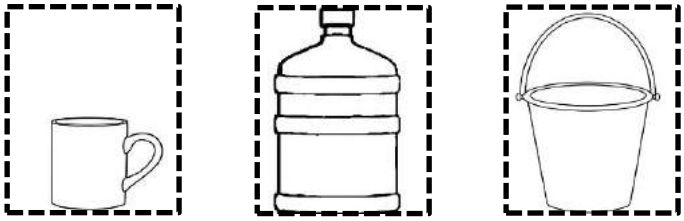

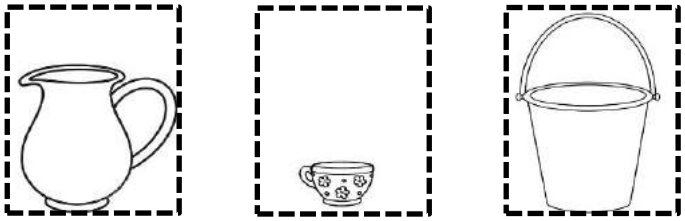