GEOMETRİK ÖRÜNTÜLER

ÖRÜNTÜ

Nesnelerin, sayıların ve şekillerin belli bir kurala göre sıralanmasına **örüntü** denir.

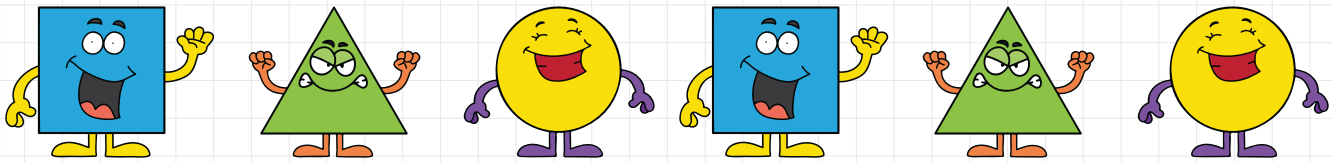

Yukarıda verilen geometrik şekiller; bir kare, bir üçgen, bir çember olacak şekilde sıralanmıştır. Yukarıda kare, üçgen, çember örüntüsü vardır.

ETKİNLİK

Aşağıdaki geometrik şekillerden oluşan örüntülerde eksik bırakılan geometrik cisimleri çizip örüntüleri tamamlayınız.

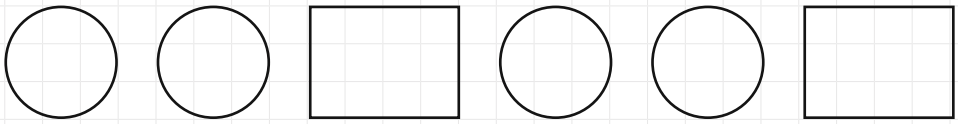

....

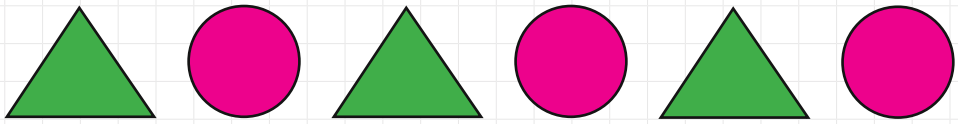

....

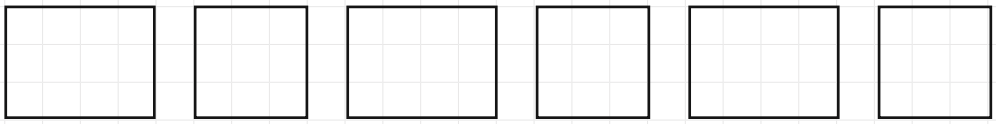

....

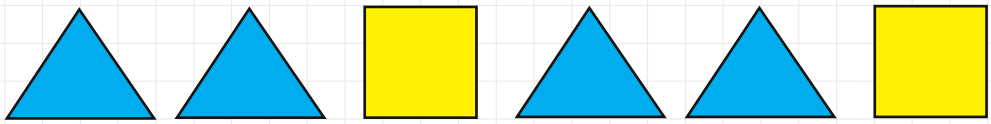

....

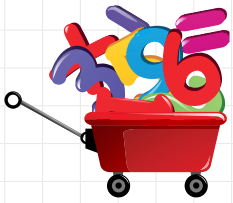

GEOMETRİK ÖRÜNTÜLER

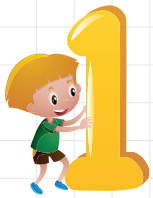

ÖRÜNTÜ

Aşağıdaki örüntülerin kuralını bulun. Verilen örnekteki gibi kuralı örüntünün karşısına yazınız.

Verilen Örüntü	Örüntünün Kuralı
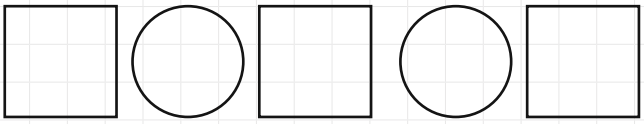	1 kare, 1 çember
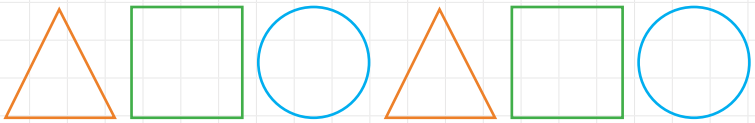	
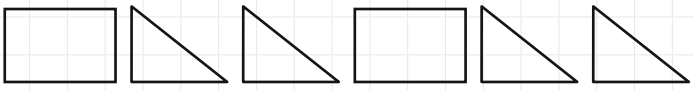	
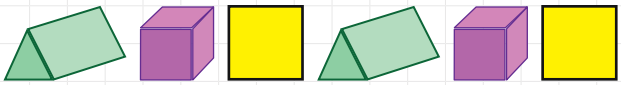	
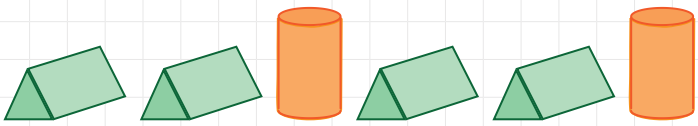	
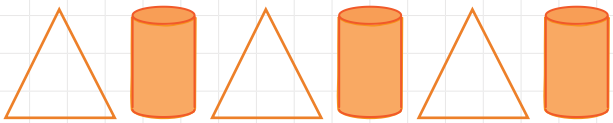	

GEOMETRİK ÖRÜNTÜLER

ÖRÜNTÜ TAMAMLAMA

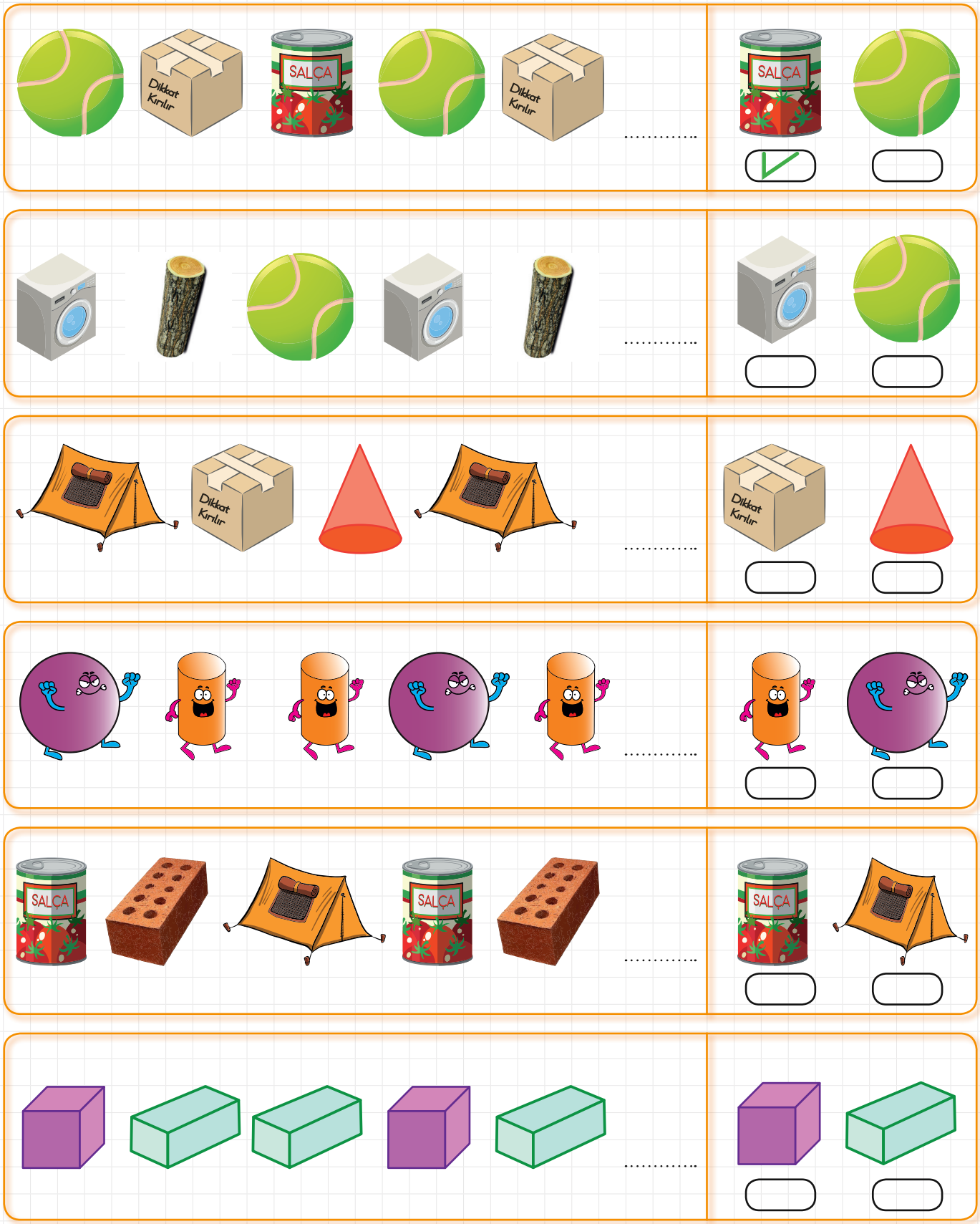

Aşağıdaki örüntülerde noktalı alana hangi cisim gelmelidir? Yanda verilen cisimlerden doğru olanı bulup işaretleyiniz.

GEOMETRİK ÖRÜNTÜLER

ÖRÜNTÜ TAMAMLAMA

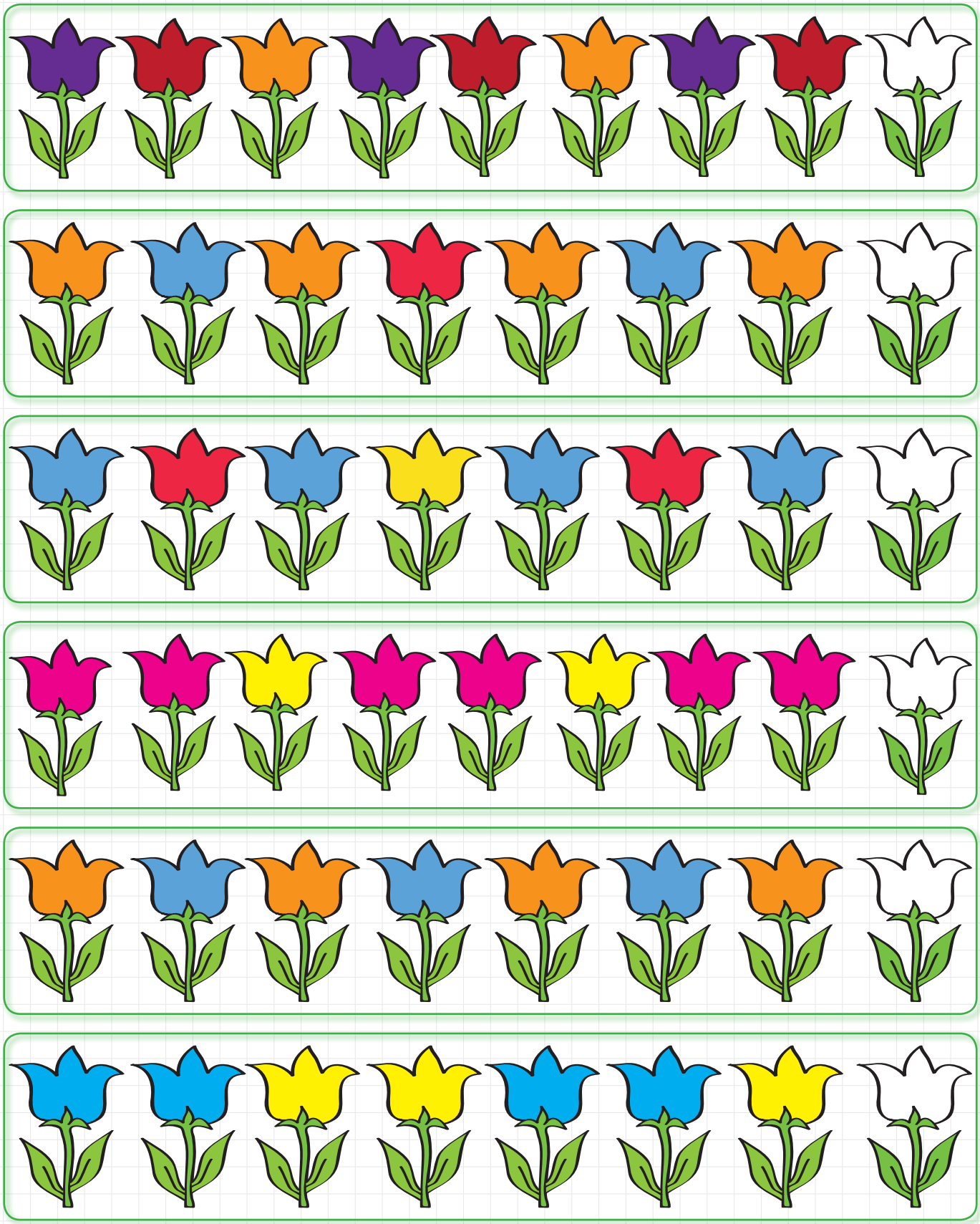

Aşağıda verilen lale desenini tamamlamak için her satırdaki son laleyi örüntüye göre boyayın.

ÖRÜNTÜ TAMAMLAMA

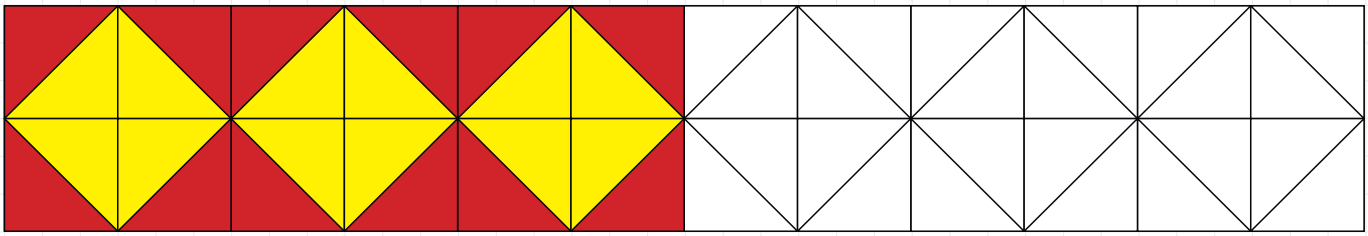

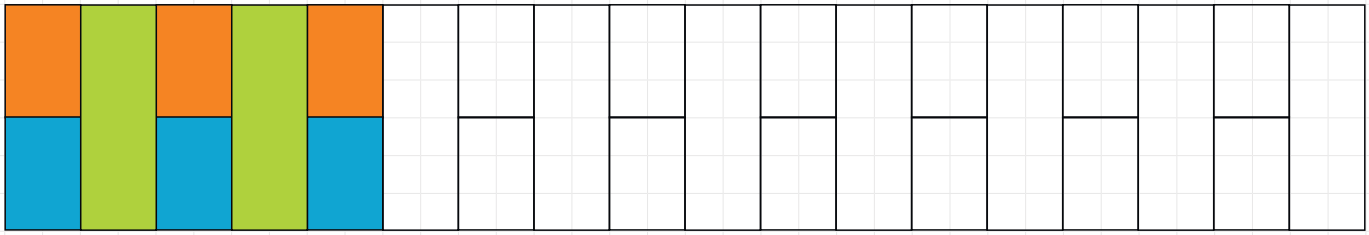

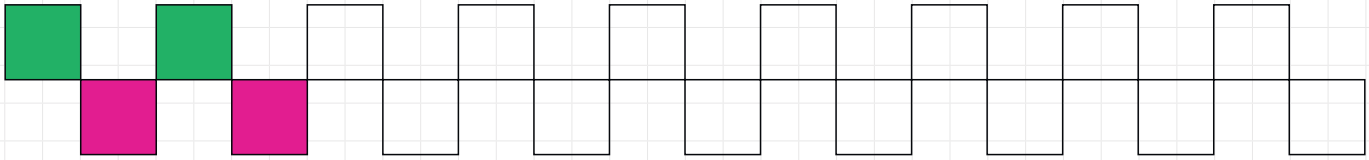

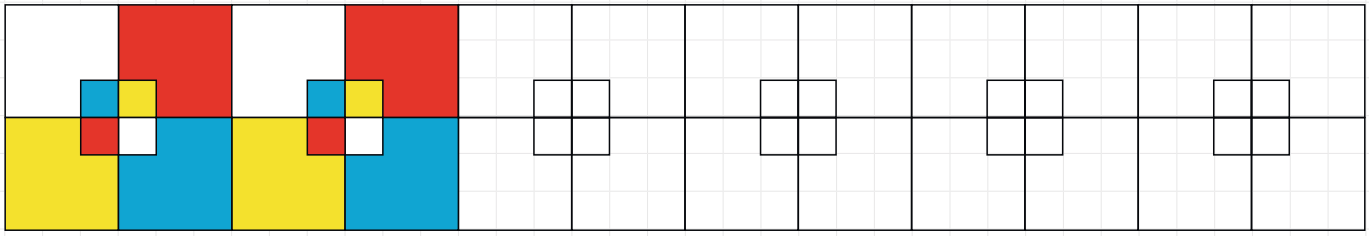

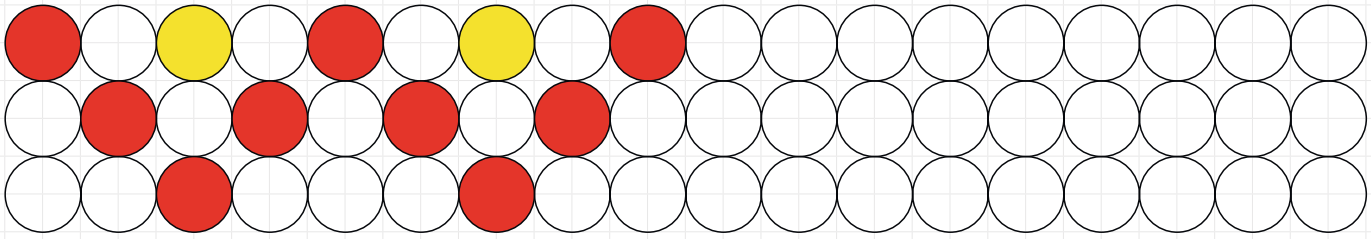

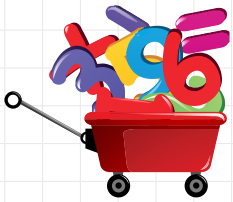

Aşağıdaki örüntülerde noktalı alana hangi cisim gelmelidir? Yanda verilen cisimlerden doğru olanı bulup işaretleyiniz.

GEOMETRİK ÖRÜNTÜLER

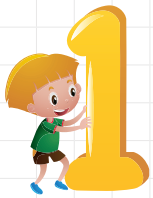

ÖRÜNTÜ TAMAMLAMA

Aşağıdaki şekilleri verilen örüntü kurallarına göre boyayın.

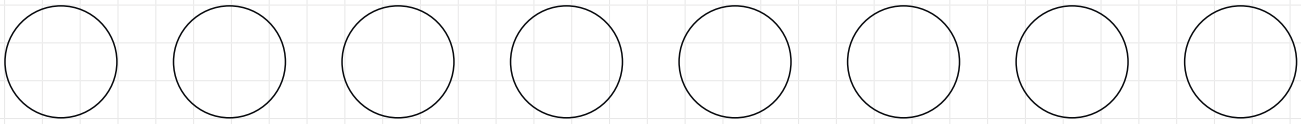

Kural: 2 mavi, 2 kırmızı çember boyama şeklinde devam eder.

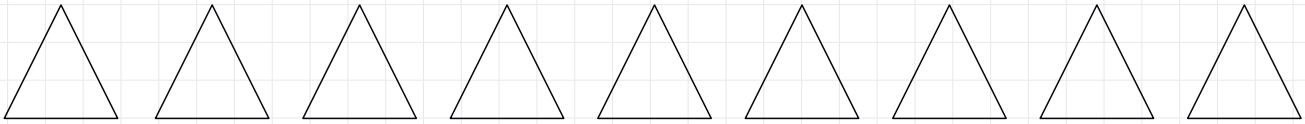

Kural: 1 kırmızı, 1 mavi, 1 yeşil üçgen boyama şeklinde devam eder.

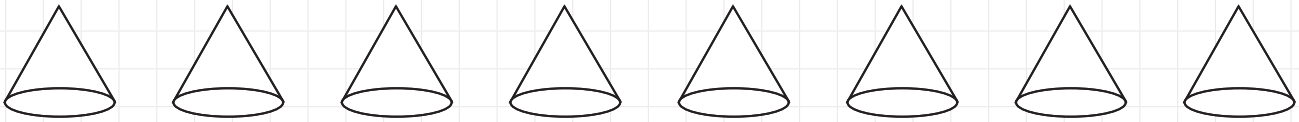

Kural: 3 kırmızı, 1 sarı koni boyama şeklinde devam eder.

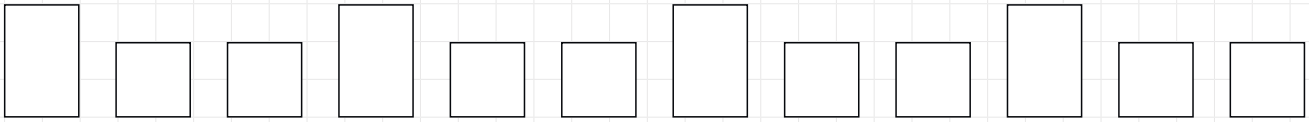

Kural: 1 pembe dikdörtgen, 2 sarı kare boyama şeklinde devam eder.

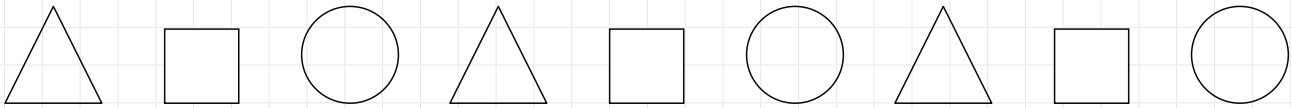

Kural: 1 mavi üçgen, 1 siyah kare, 1 yeşil çember boyama şeklinde devam eder.

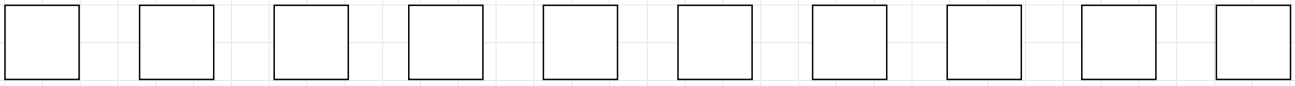

Kural: 1 lacivert, 4 sarı kare boyama şeklinde devam eder.